LESSON 9

Date: _____

TIME SIGNATURES

$\frac{4}{4}$

→ four beats in a bar

→ the quarter note (♩) gets one beat

Based on the example above, fill in the definitions for the following time signatures.

$\frac{3}{4}$

→ 3 beats in a bar

→ the quarter note gets 1 beat

$\frac{2}{4}$

→ 2 beats in a bar

→ the quarter note gets 1 beat

NEW NOTE!

dotted half note 𝅗𝅥. = 3 beats

WHOLE REST (new definition)

A *whole rest* 𝄻 fills up a whole bar with silence. That means that it can get 2, 3, or 4 beats depending on the *time signature*.

PRACTICE

1.

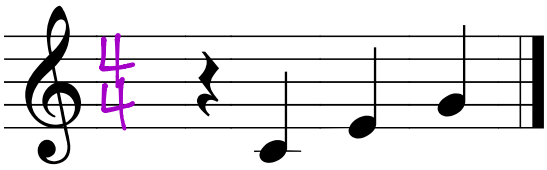

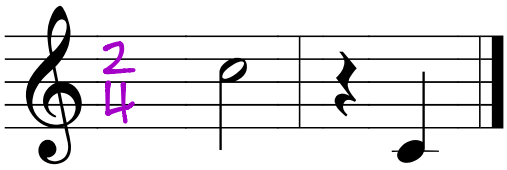

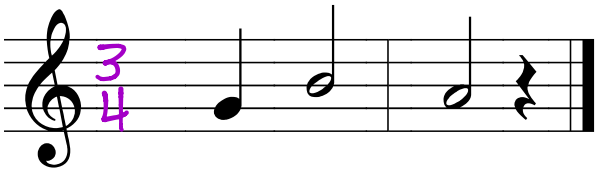

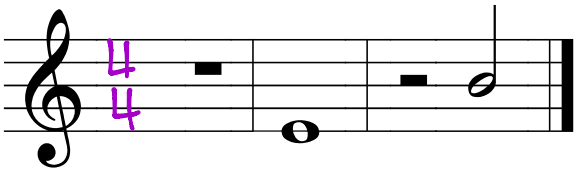

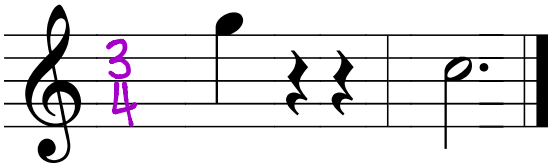

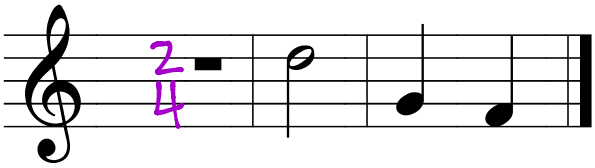

Add the correct time signature for each of the following musical bars.
   Note: The time signature is always written after the clef.

2.

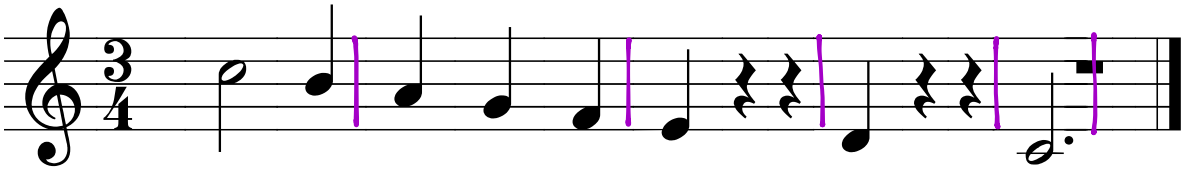

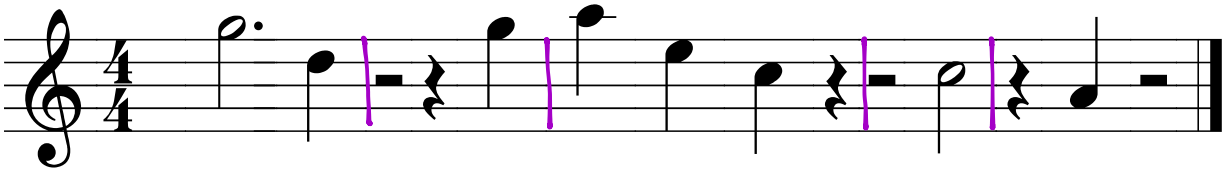

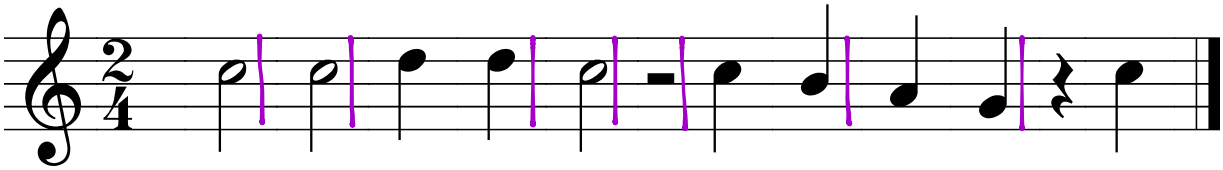

Add bar lines to the following music.