LESSON 18: REVIEW

Date: _____

1. Complete the following chart.

SYMBOL	NAME	DURATION
	quarter note	
		½ beat of sound
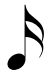		
		2 beats of sound
	whole note	
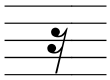		
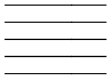		1 beat of silence
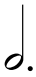		
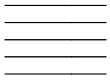	eighth rest	

2. Complete each of the following musical equations by filling in the blank with a number.

5 ♪ = _____ 𝅘𝅥𝅯 _____ 𝅘𝅥𝅰 = 2 ♩

♪ ♪ ♩ ♩ 𝅗𝅥 ♪ ♪ = _____ ♩ _____ 𝅗𝅥 = 𝅗𝅥. ♩ 𝅝 𝅗𝅥 𝅗𝅥

3.

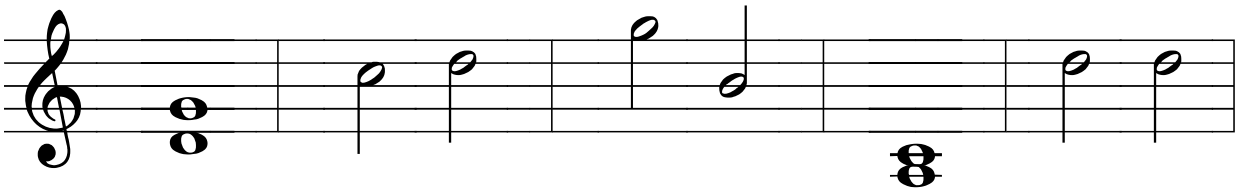

Determine the size of each of the following intervals.

4.

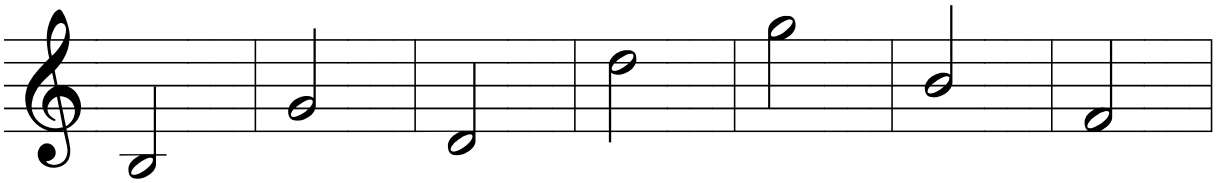

Write the following intervals *above* each note to form ascending melodic intervals.

2 5 6 3 4 7 8