# LESSON 22: REVIEW

Date: _____

1. Complete the following chart.

| SYMBOL | NAME | DURATION |
|---|---|---|
| | quarter note | |
| | | ½ beat of sound |
| 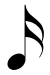 | | |
| | | 2 beats of sound |
| | whole note | |
| 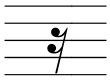 | | |
| 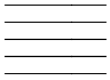 | | 1 beat of silence |
| 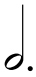 | | |
| 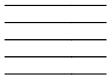 | eighth rest | |

2. Complete each of the following musical equations by filling in the blank with a number.

5 ♪ = _____ 𝅘𝅥𝅯 _____ 𝅘𝅥𝅰 = 2 ♩

♪ ♪ ♩ ♩ 𝅗𝅥 ♪ ♪ = _____ ♩ _____ 𝅗𝅥 = 𝅗𝅥. ♩ 𝅝 𝅗𝅥 𝅗𝅥

3.

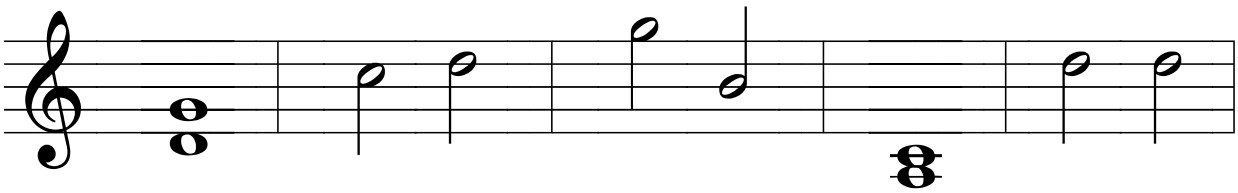

Determine the size of each of the following intervals.

4.

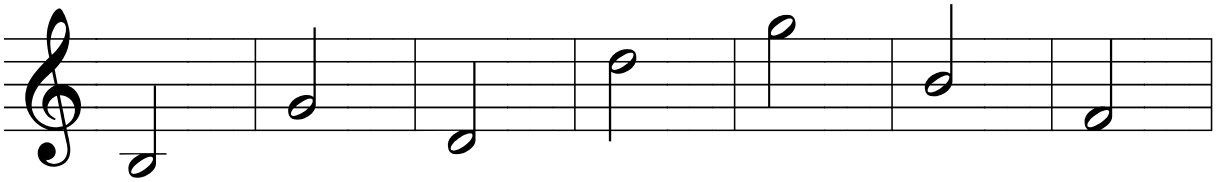

Write the following intervals *above* each note to form ascending melodic intervals.

2 5 6 3 4 7 8

5.

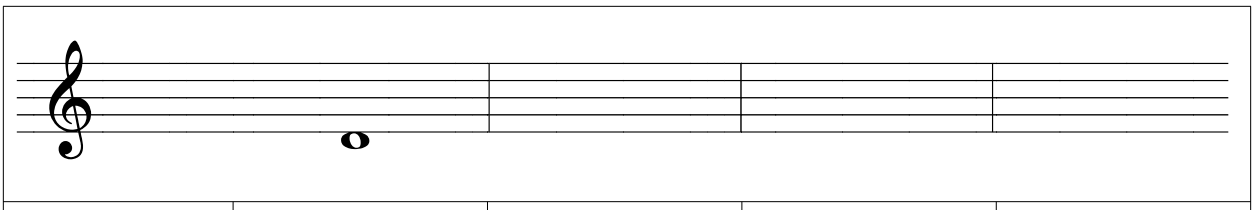

Complete the following chart.

| | | | | |
|---|---|---|---|---|
| Letter Name | ___ | 3rd string A | ___ | ___ |
| Fingering Chart | | | | |
| Fingering | __/__ | __/__ | __/__ | 1/3 |